Gasses, liquids and solids

Name.....

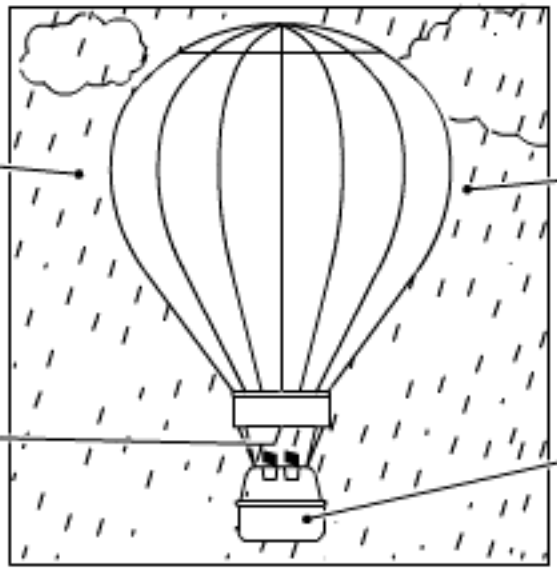

Look at the pictures. Write in each box whether the part is a solid, a liquid or a gas.

Sky

Raindrop

Hot air

Basket

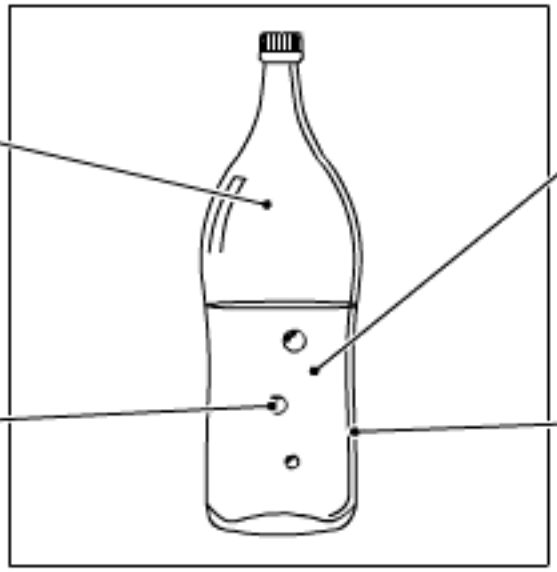

Air

Lemonade

Bubble

Bottle

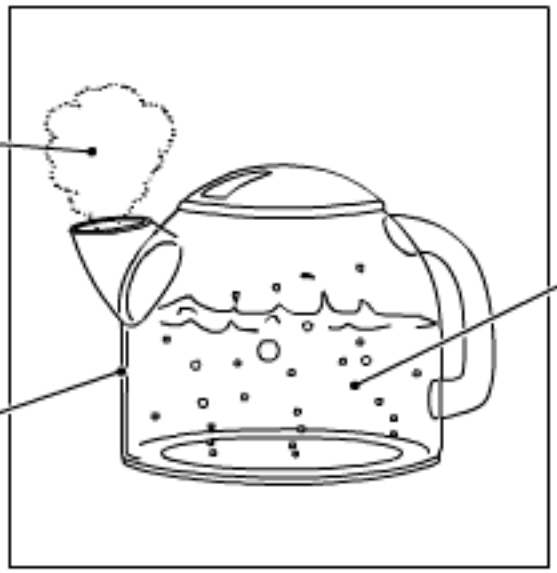

Steam

Water

Kettle

BBC©2009