Name..... Date .....

Fill in the blanks in these sums to show how much fruit is on each tray

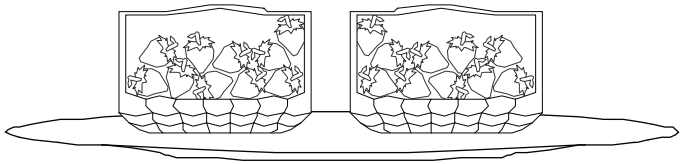

2 x 10 = ....

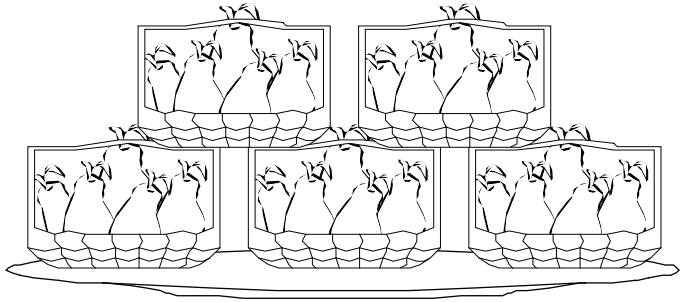

.... x 5 = 25

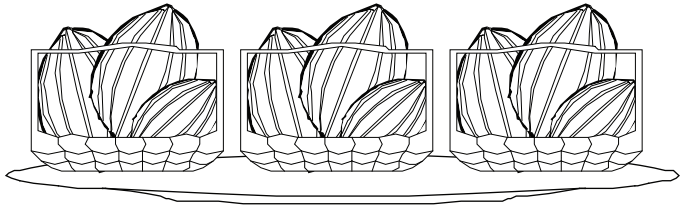

3 x 3 = ....

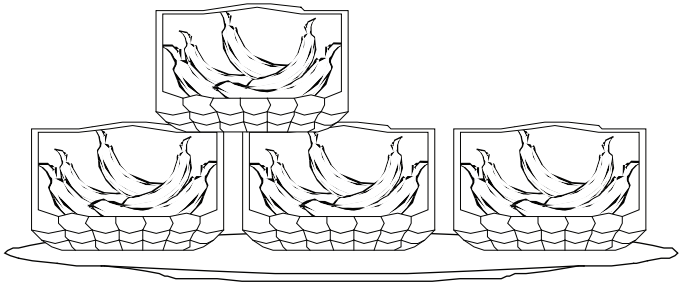

4 x 5 = ....

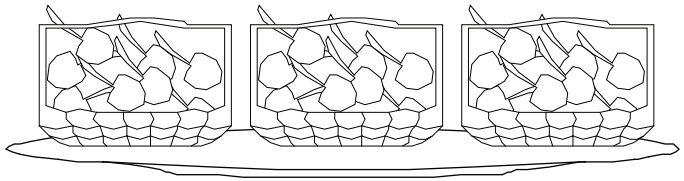

3 x .... = 24

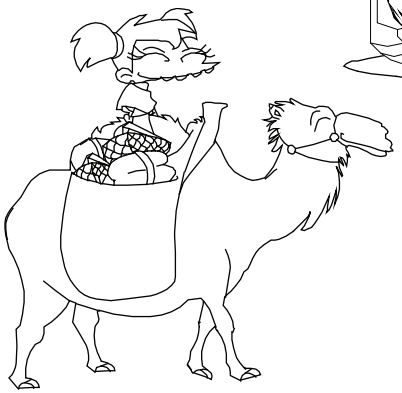

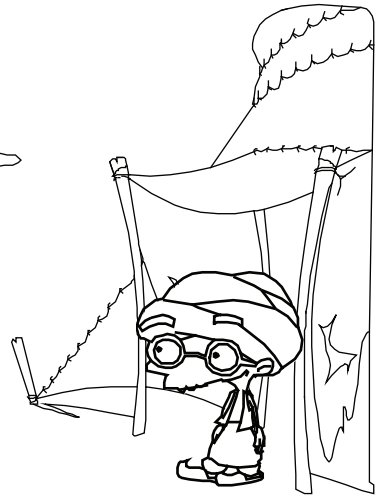