Fill in the blanks in these sums to show how much fruit is on each tray.

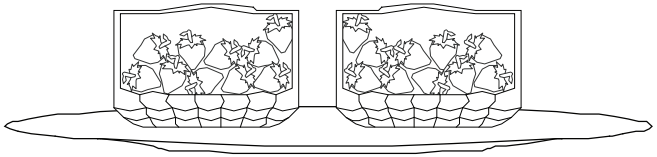

2 x 10 = ...

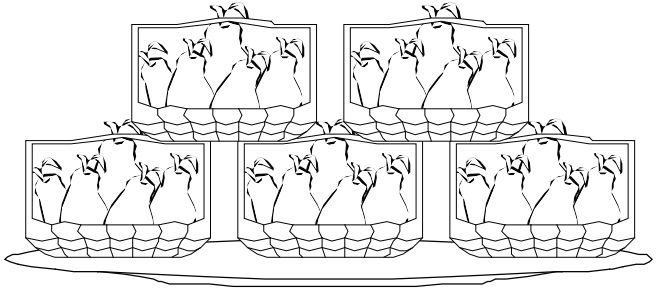

.... x 5 = 25

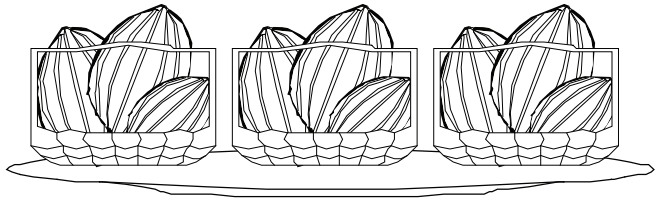

3 x 3 = ...

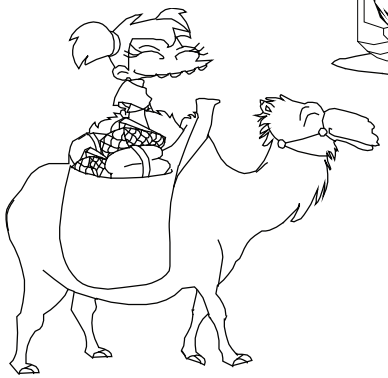

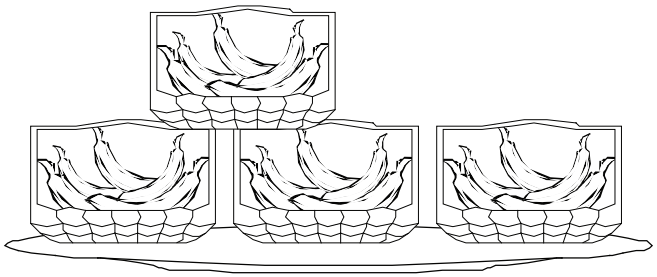

5 x 4 = ...

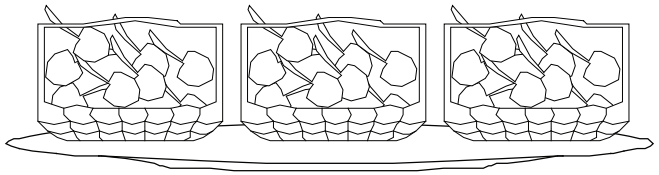

3 x .... = 24

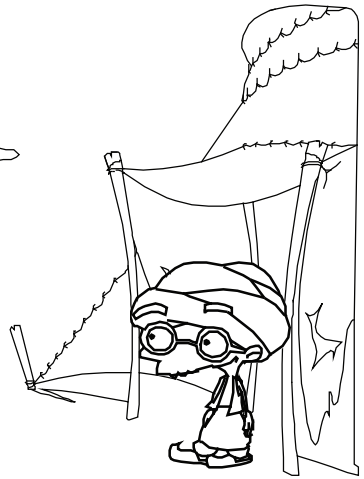

BBC © 2011